Angle Rules

Right angle = 90°	Straight angle = 180°	Full circle = 360°
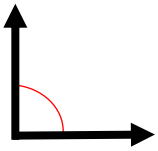	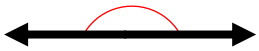	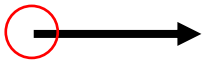
Triangle = 180°	**Quadrilateral = 360°**	**Opposite = equal**
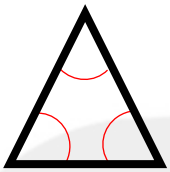	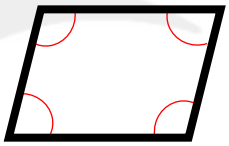	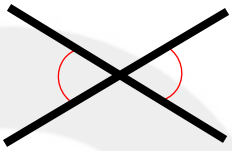
Alternate = equal **Z RULE**	**Corresponding = equal** **F RULE**	**Supplementary = 180°** **U or C RULE**
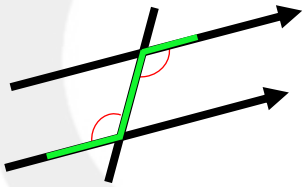	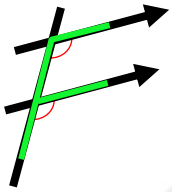	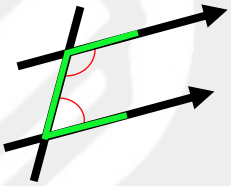

Instructions: Find the missing angles below

1	2	3	4
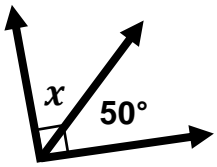	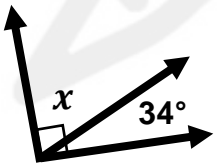	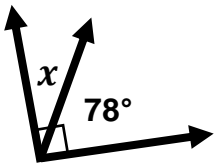	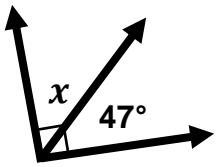
Find x.	Find x.	Find x.	Find x.

5	6	7	8
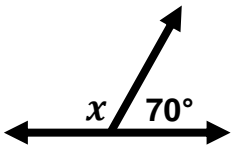 Find x.	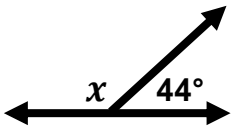 Find x.	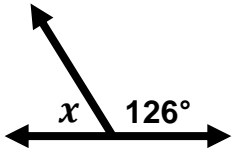 Find x.	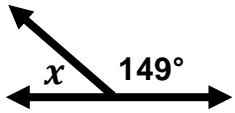 Find x.

9	10	11	12
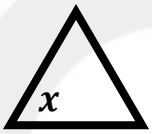 Find x.	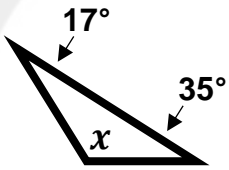 Find x.	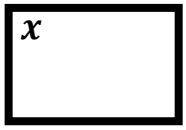 Find x.	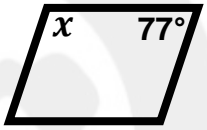 Find x.

13	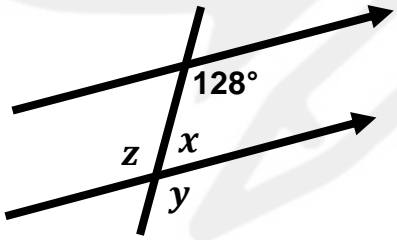	Find x, y and z.
14	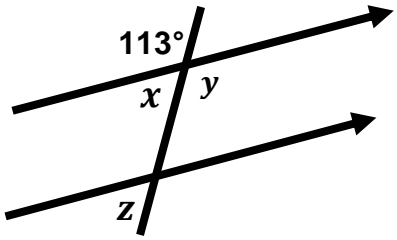	Find x, y and z.

Angle Rules

Right angle = 90°	Straight angle = 180°	Full circle = 360°
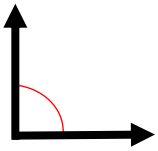	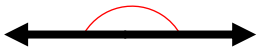	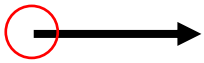
Triangle = 180°	**Quadrilateral = 360°**	**Opposite = equal**
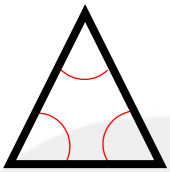	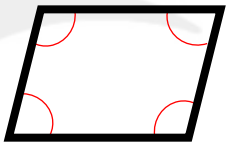	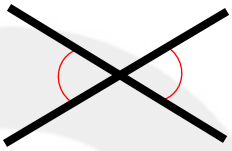
Alternate = equal **Z RULE**	**Corresponding = equal** **F RULE**	**Supplementary = 180°** **U or C RULE**
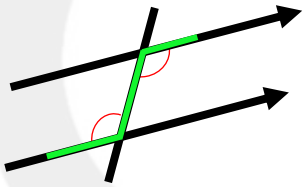	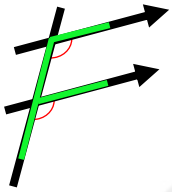	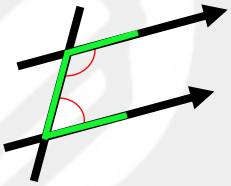

Instructions: Find the missing angles below

1	2	3	4
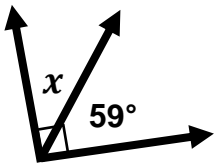	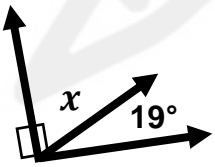	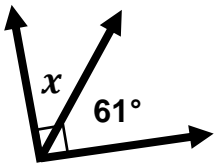	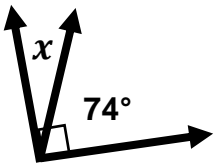
Find x.	Find x.	Find x.	Find x.

5	6	7	8
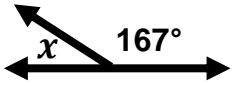	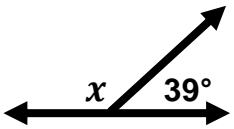	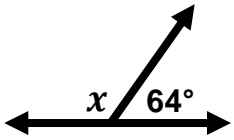	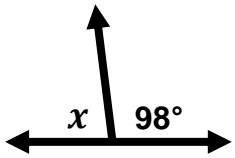
Find x.	Find x.	Find x.	Find x.

9	10	11	12
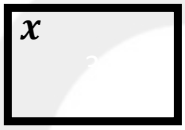	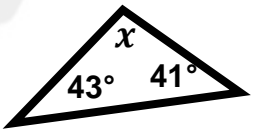	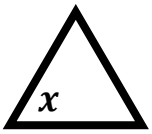	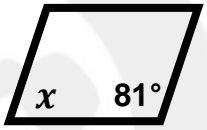
Find x.	Find x.	Find x.	Find x.

13	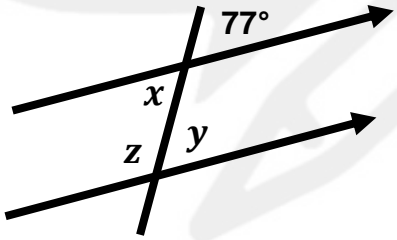	Find x, y and z.
14	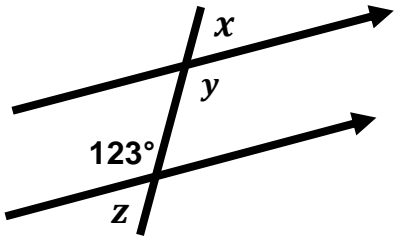	Find x, y and z.