CLOUD TUITION
COLLABORATIVE LEARNING

M2SUB1.1

Domino Subtraction

Instructions: Count and subtract the dots on each domino. Write the number sentence below.

1	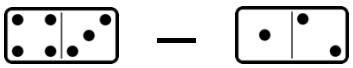			10	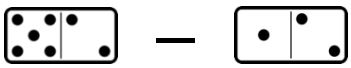		
2	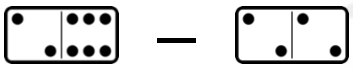			11	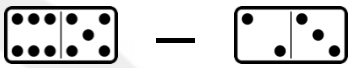		
3	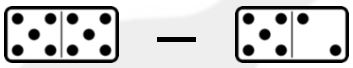			12	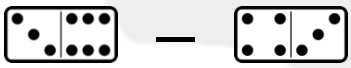		
4	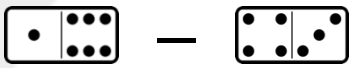			13	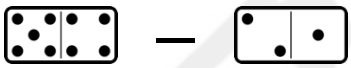		
5	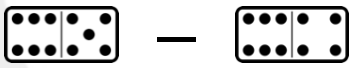			14	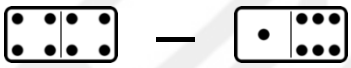		
6	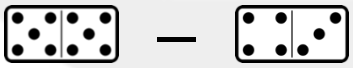			15	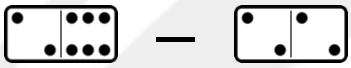		
7	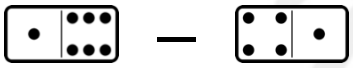			16	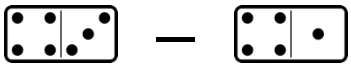		
8	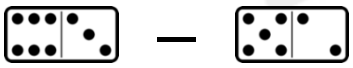			17	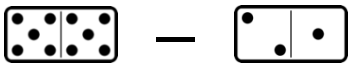		
9	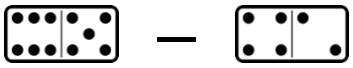			18	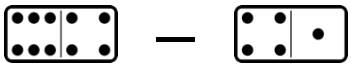		

CLOUD TUITION
COLLABORATIVE LEARNING

M2SUB1.1

1	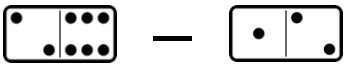			12	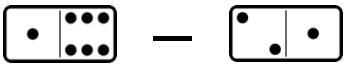		
2	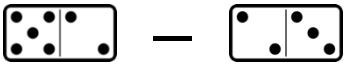			13	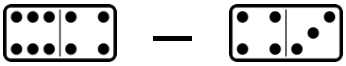		
3	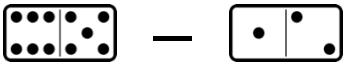			14	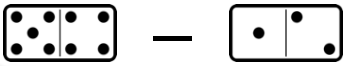		
4	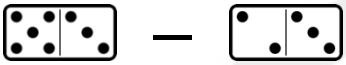			15	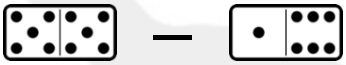		
5	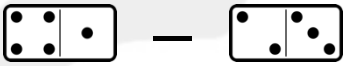			16	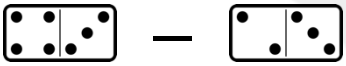		
6	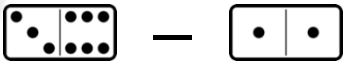			17	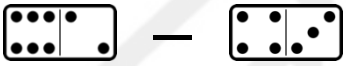		
7	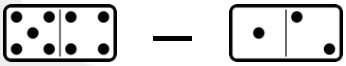			18	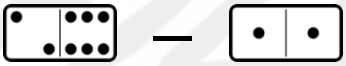		
8	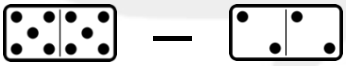			19	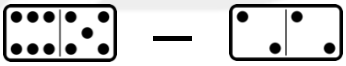		
9	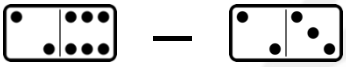			20	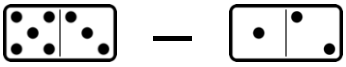		
10	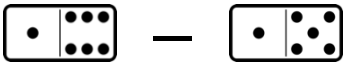			21	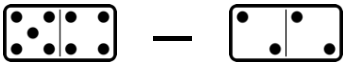		
11	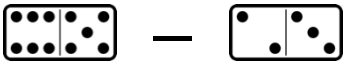			22	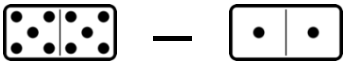		

CLOUD TUITION
COLLABORATIVE LEARNING

M2SUB1.2

Domino Subtraction

Instructions: Count and subtract the dots on each domino. Write the number sentence below.

1	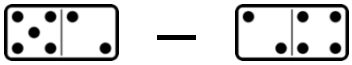			10	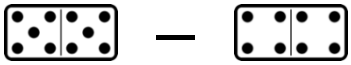		
2	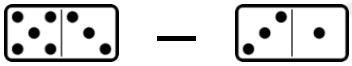			11	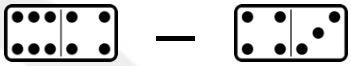		
3	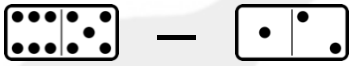			12	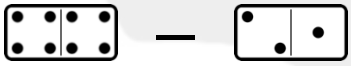		
4	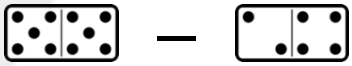			13	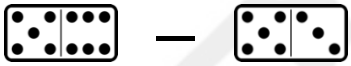		
5	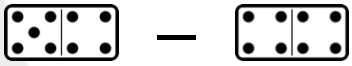			14	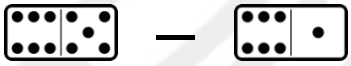		
6	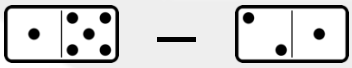			15	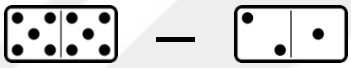		
7	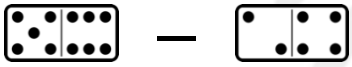			16	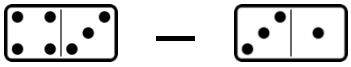		
8	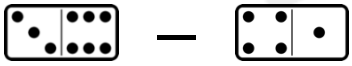			17	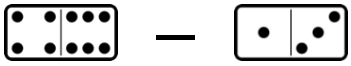		
9	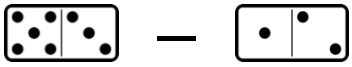			18	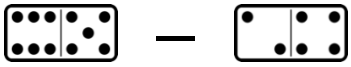		

CLOUD TUITION
COLLABORATIVE LEARNING

M2SUB1.2

1	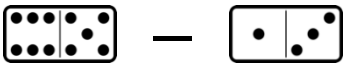			12	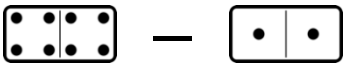		
2	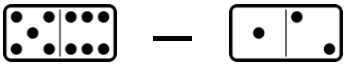			13	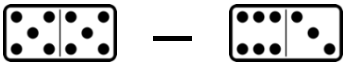		
3	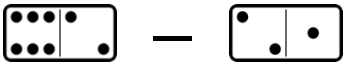			14	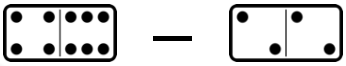		
4	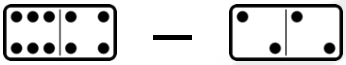			15	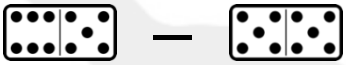		
5	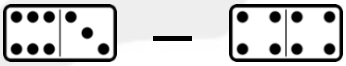			16	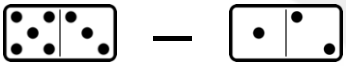		
6	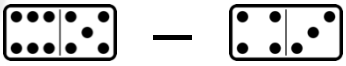			17	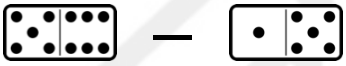		
7	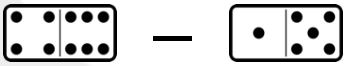			18	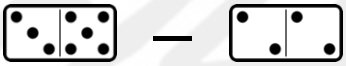		
8	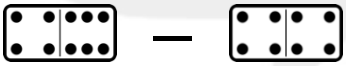			19	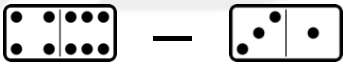		
9	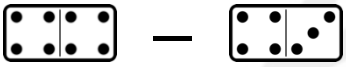			20	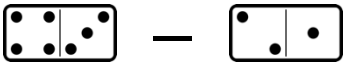		
10	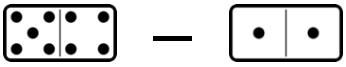			21	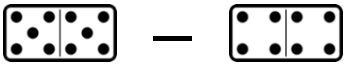		
11	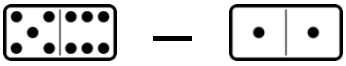			22	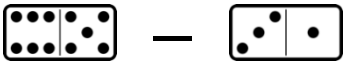		