CLOUD TUITION
COLLABORATIVE LEARNING

M3SUB1.1

Subtracting Money

Instructions: Count the amount of money in each purse.

1	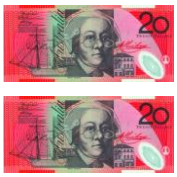	– 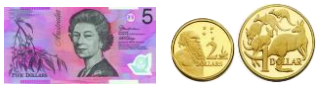	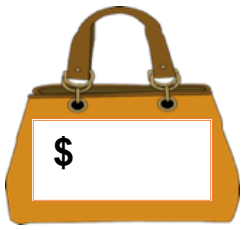 $
2	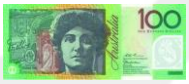	– 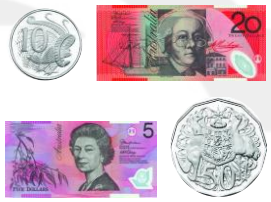	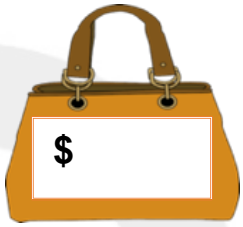 $
3	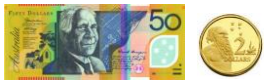	– 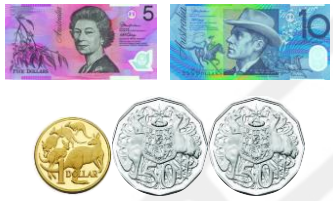	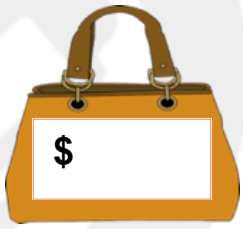 $
4	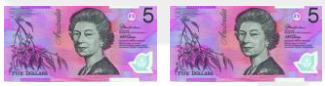	– 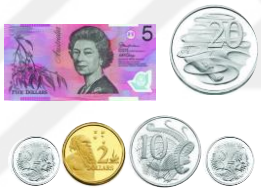	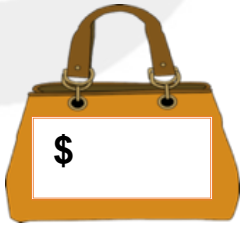 $
5	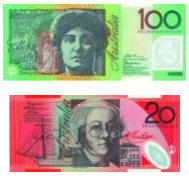	– 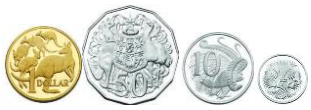	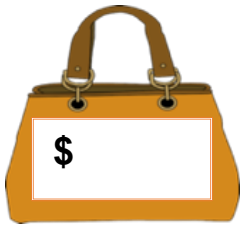 $

CLOUD TUITION
COLLABORATIVE LEARNING

M3SUB1.1

6	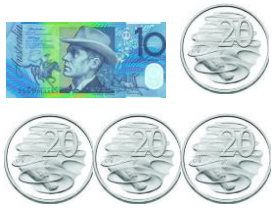	– 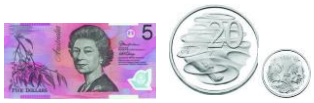	$
7	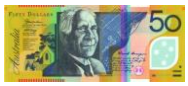	– 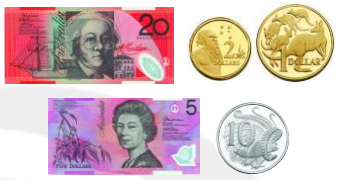	$
8	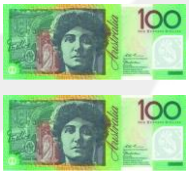	– 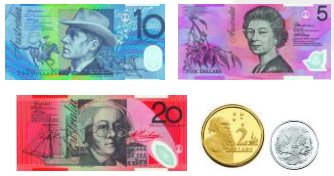	$
9	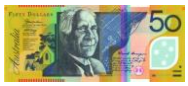	– 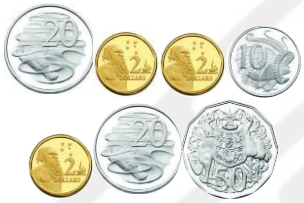	$
10	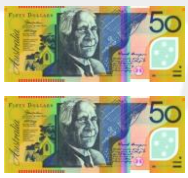	– 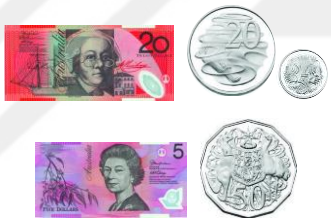	$
11	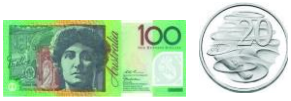	– 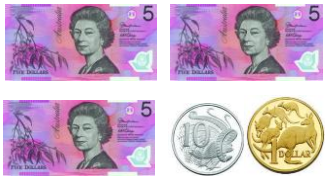	$

CLOUD TUITION
COLLABORATIVE LEARNING

M3SUB1.2

Subtracting Money

Instructions: Count the amount of money in each purse.

1	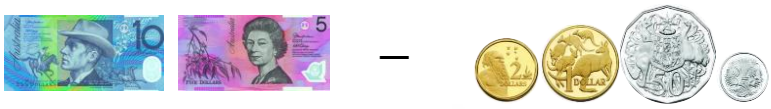	–	$
2	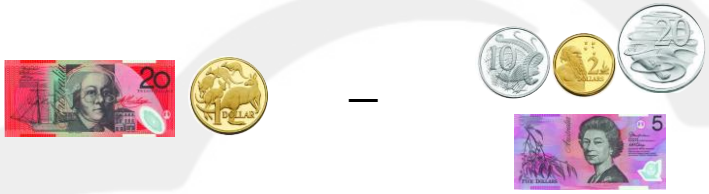	–	$
3	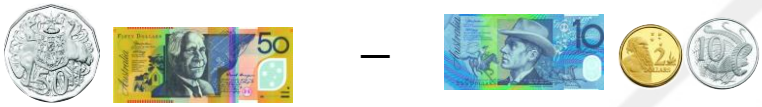	–	$
4	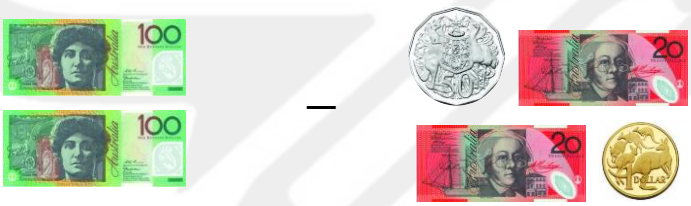	–	$
5	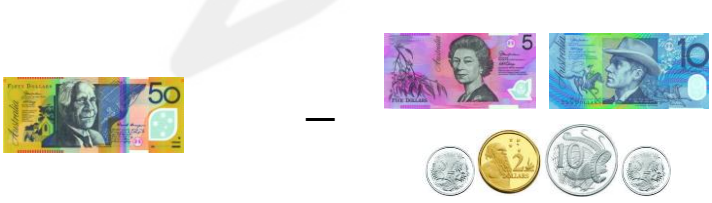	–	$

CLOUD TUITION
COLLABORATIVE LEARNING

M3SUB1.2

6	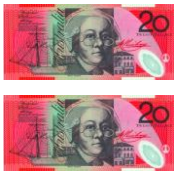	– 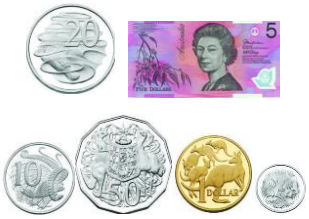	$
7	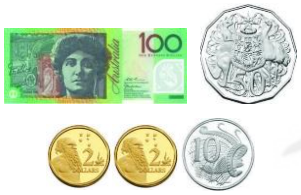	– 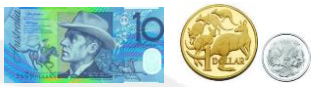	$
8	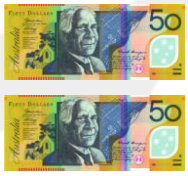	– 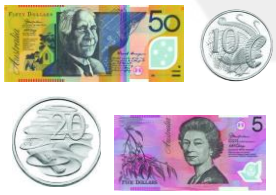	$
9	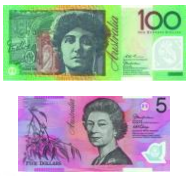	– 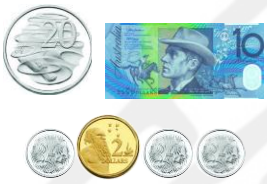	$
10	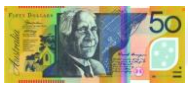	– 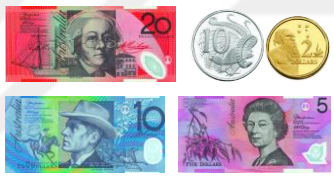	$
11	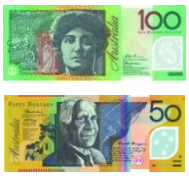	– 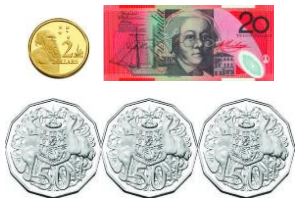	$