CLOUD TUITION
COLLABORATIVE LEARNING

M2SUB3.1

Subtracting Money

Instructions: Count the amount of money in each purse.

1	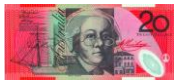 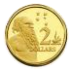 – 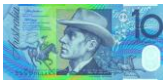		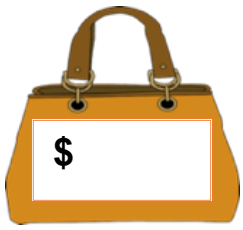 $
2	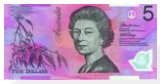 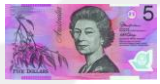 – 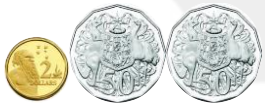		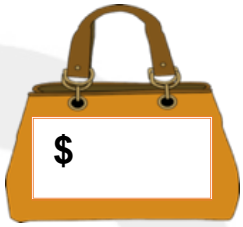 $
3	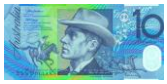 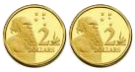 – 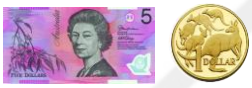		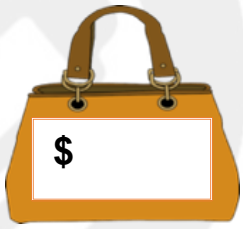 $
4	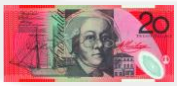 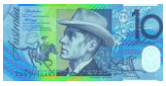 – 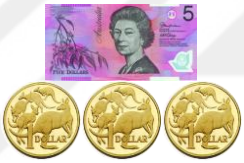		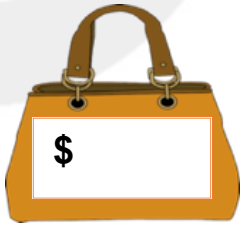 $
5	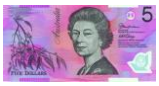 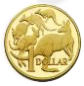 – 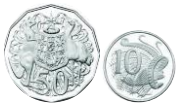		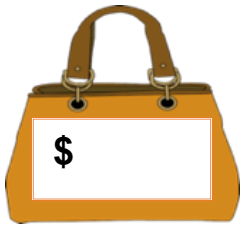 $

CLOUD TUITION
COLLABORATIVE LEARNING

M2SUB3.1

6	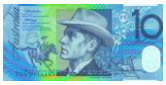	– 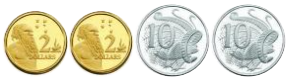	$
7	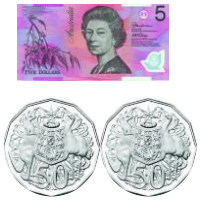	– 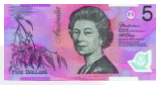	$
8	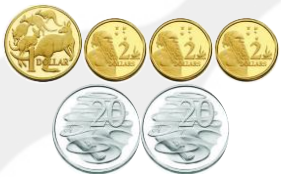	– 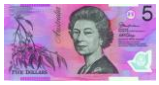	$
9	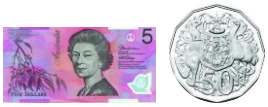	– 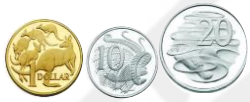	$
10	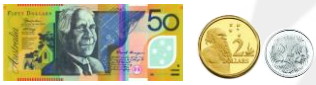	– 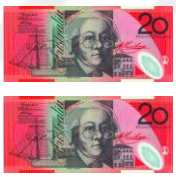	$
11	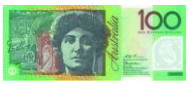	– 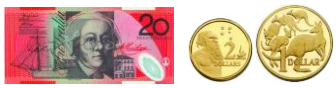	$

CLOUD TUITION
COLLABORATIVE LEARNING

M2SUB3.1

Subtracting Money

Instructions: Count the amount of money in each purse.

1	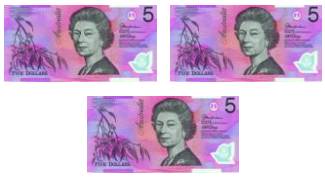	– 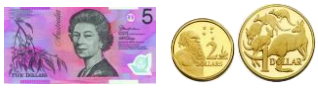	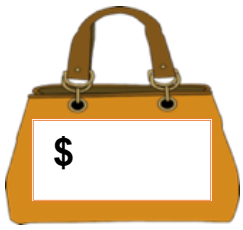 $
2	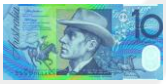	– 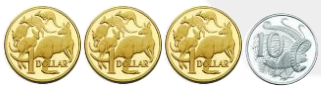	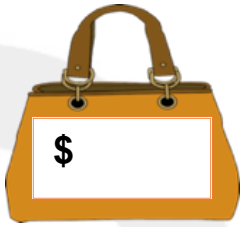 $
3	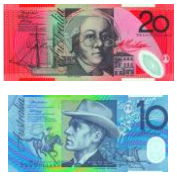	– 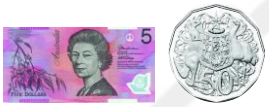	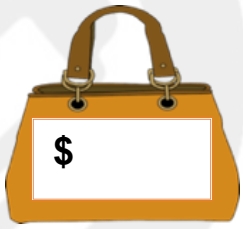 $
4	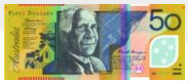	– 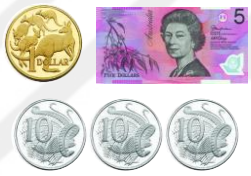	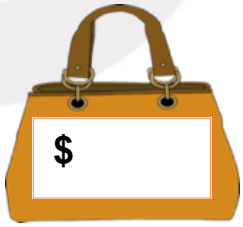 $
5	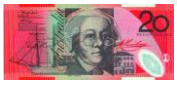	– 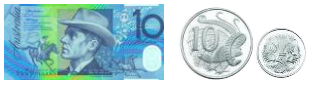	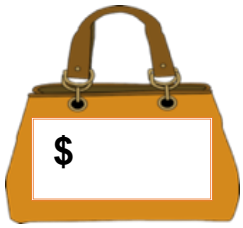 $

CLOUD TUITION
COLLABORATIVE LEARNING

M2SUB3.1

6	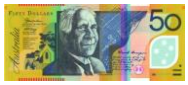	–	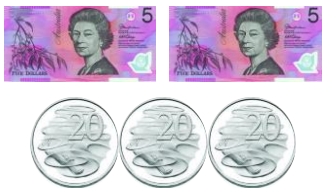	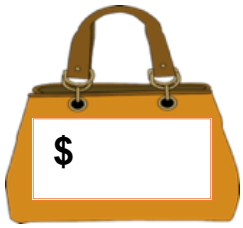 $
7	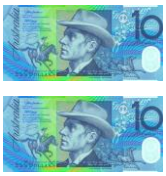	–	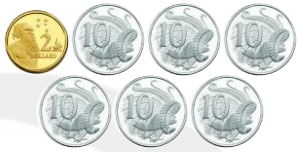	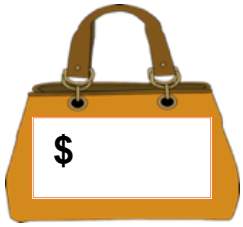 $
8	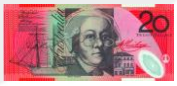	–	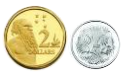	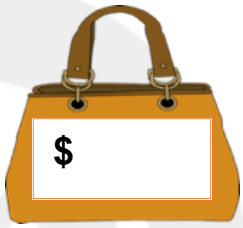 $
9	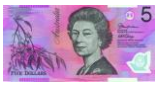	–	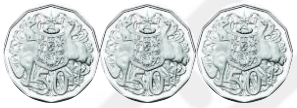	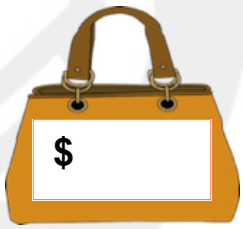 $
10	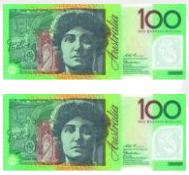	–	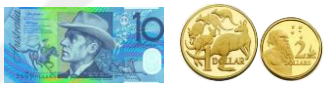	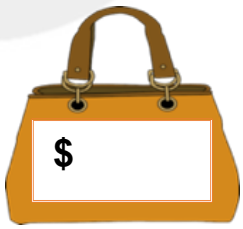 $
11	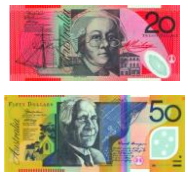	–	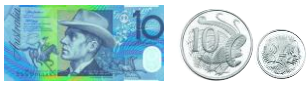	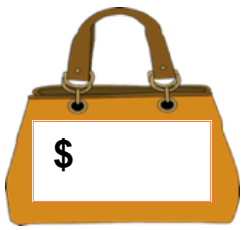 $